Name:_____

Ways to Make 5

Complete the number bond & show ways to make 5. Then write the equation.

5 — 3		___ + ___ = 5
5 — 5		___ + ___ = 5
5 — 1		___ + ___ = 5
5 — 0		___ + ___ = 5
5 — 2		___ + ___ = 5
5 — 4		___ + ___ = 5

TenderLovingKindergarten 2017